Name _____

Daily Common Core Review
1-1

1. Which is less than 20 songs?

Ⓐ 19 songs

Ⓑ 20 songs

Ⓒ 21 songs

Ⓓ 22 songs

2. Find the sum.

5 + 2 = _____

Ⓐ 6

Ⓑ 7

Ⓒ 9

Ⓓ 10

3.

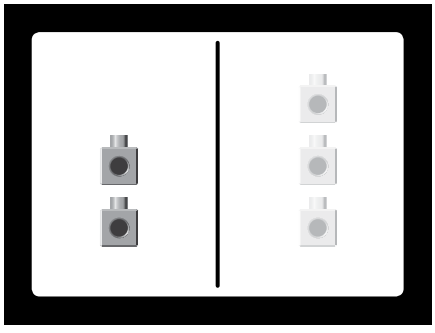

Write an addition sentence for the picture.

_____ + _____ = _____

4.

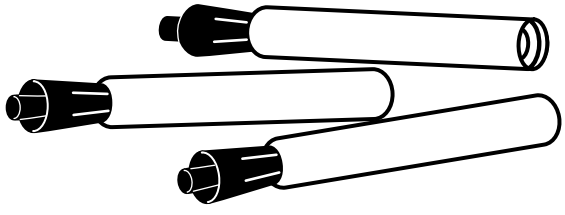

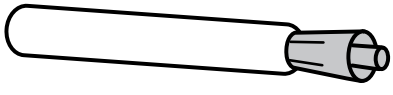

Write an addition sentence.
Tim has 3 black markers and 1 gray marker.
How many markers does he have in all?

_____ + _____ = _____ _____ markers

Copyright © by Savvas Learning Company LLC. All Rights Reserved.